Tell the time to 5 minutes

White Rose MATHS

1 Match the clocks to the times.

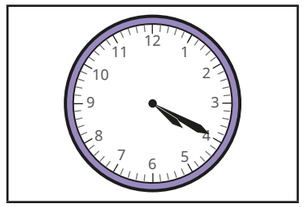

20 minutes to 9

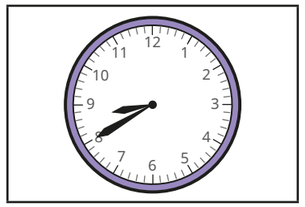

20 minutes past 4

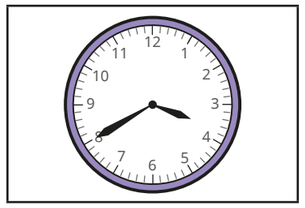

20 minutes to 4

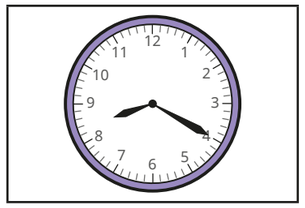

20 minutes past 8

2 Complete the table.

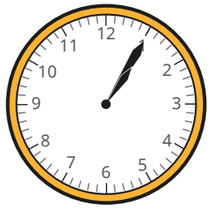	☐ minutes past 1
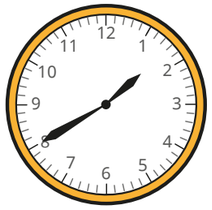	☐ minutes to 2
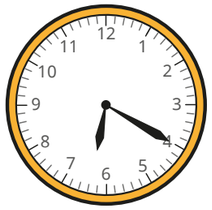	
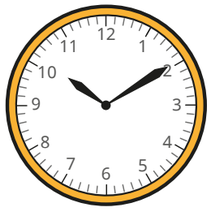	
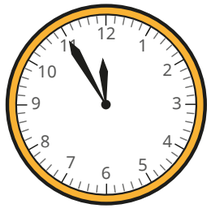	
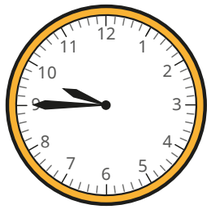	

© White Rose Education 2022

3 Draw hands on the clocks to show the times.
Some have been started for you.

a)

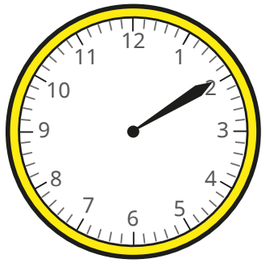

10 minutes past 3

b)

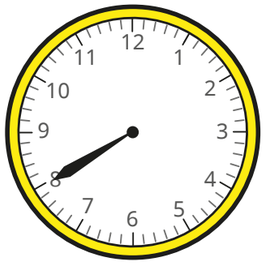

20 minutes to 10

c)

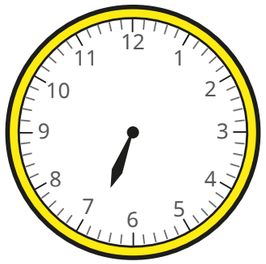

20 minutes to 7

d)

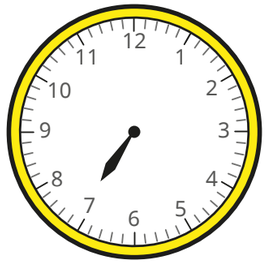

5 minutes past 7

e)

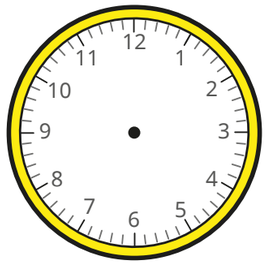

10 minutes to 11

f)

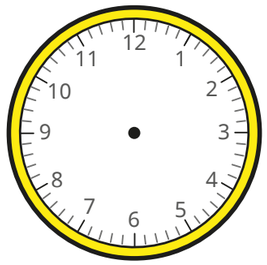

quarter past 1

g)

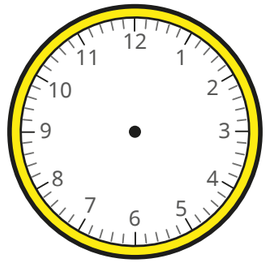

25 minutes past 9

h)

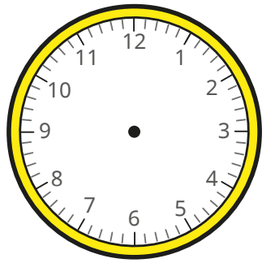

quarter to 5

4

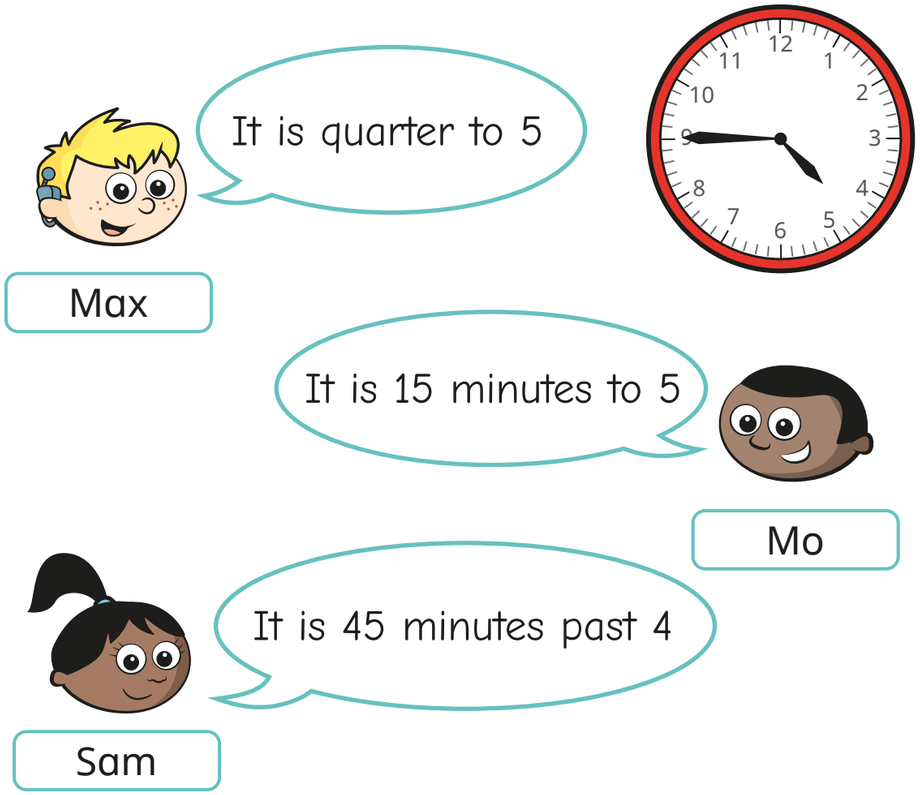

Max, Mo and Sam read the time on the clock.

Who is correct? _____

How do you know?

© White Rose Education 2022