Mixed addition and subtraction

White Rose MATHS

1

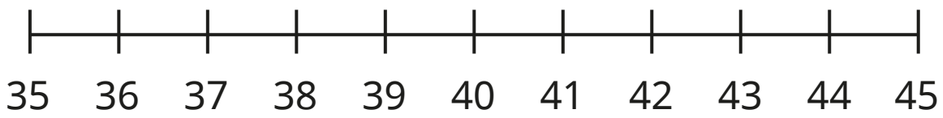

Use the number line to complete the number sentences.

a) 37 + 2 = ☐ 37 + 6 = ☐

b) 44 − 3 = ☐ 44 − 7 = ☐

2

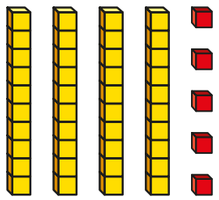

Use base 10 to complete the number sentences.

a) 45 + 23 = ☐ 45 − 23 = ☐

b) 45 + 16 = ☐ 45 − 16 = ☐

What do you notice?

3 Complete the bar models.

a)

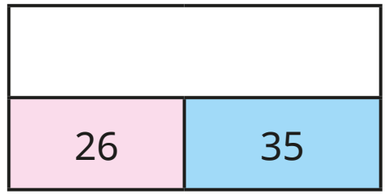

c)

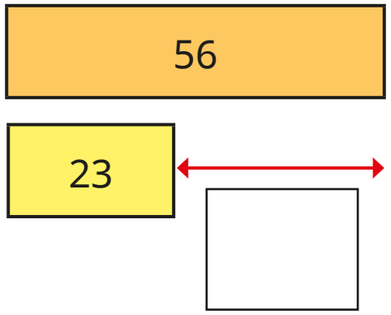

b)

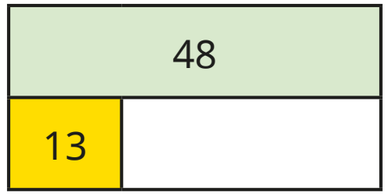

d)

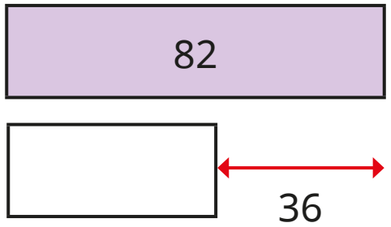

4

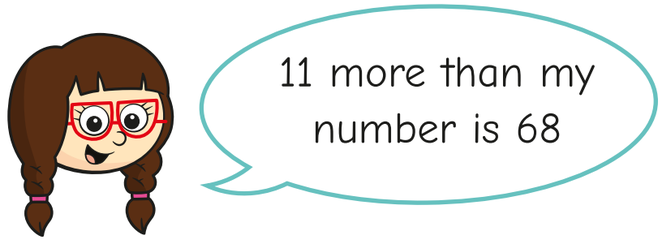

Jo is thinking of a number

What is Jo's number?

☐

© White Rose Education 2022

5 Ron and Mo each have some blue and green counters.

a)

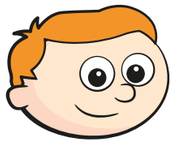

I have 34 counters. 17 of my counters are blue.

How many green counters does Ron have?

b)

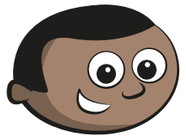

I have 34 blue counters. I have 17 more green counters than blue counters.

How many green counters does Mo have?

6

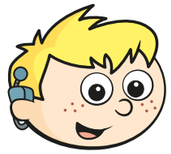

Max, Sam and Kim are each thinking of a number.

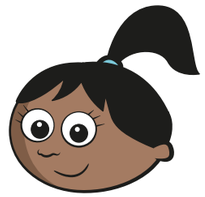

Max

My number is 28 more than Kim's number.

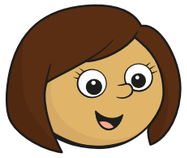

Sam

My number is 35

Kim

My number is 16 less than Sam's number.

What number is Max thinking of?

© White Rose Education 2022