Measure in centimetres and millimetres

White Rose MATHS

1 What is the length of each line?

a)

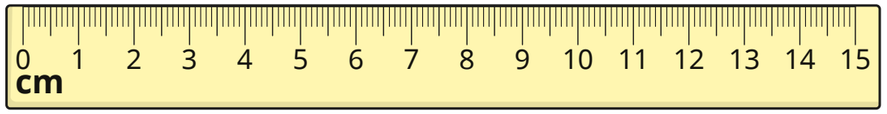

☐ cm and ☐ mm

b)

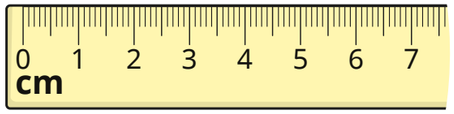

☐ cm and ☐ mm

c)

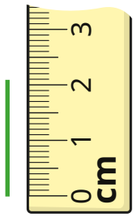

☐ cm and ☐ mm

d)

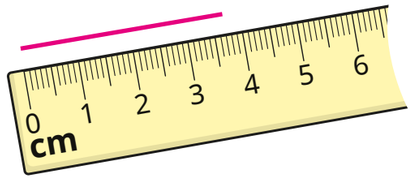

☐ cm and ☐ mm

2

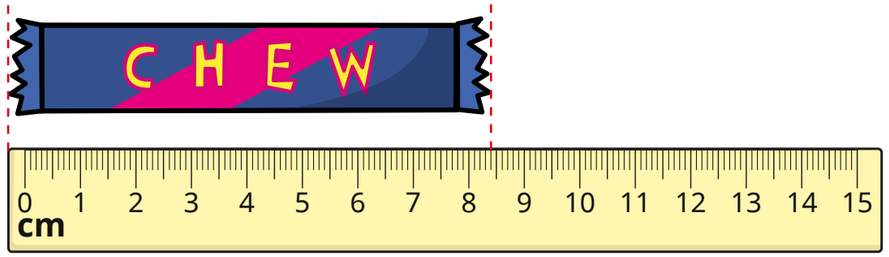

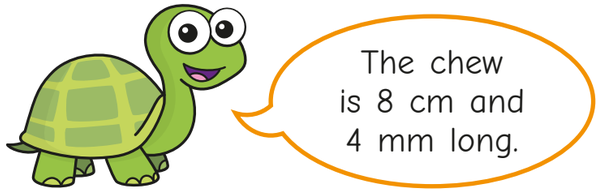

Tiny is measuring the length of a sweet chew.

What mistake has Tiny made?

_____

_____

3

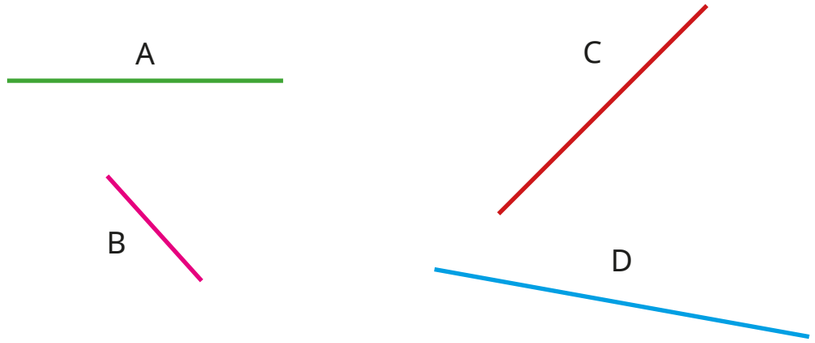

Measure the lengths of the lines.

Give your answers in centimetres and millimetres.

A ☐ cm and ☐ mm

B ☐ cm and ☐ mm

C ☐ cm and ☐ mm

D ☐ cm and ☐ mm

© White Rose Education 2022

4 Measure the lengths of some items in your classroom.

Sort your items into the table.

Less than 80 mm	Between 80 mm and 150 mm	Greater than 150 mm

5 Use a ruler to draw lines of these lengths.

a) 5 cm and 7 mm

b) 9 cm and 1 mm

c) 2 cm and 3 mm

6

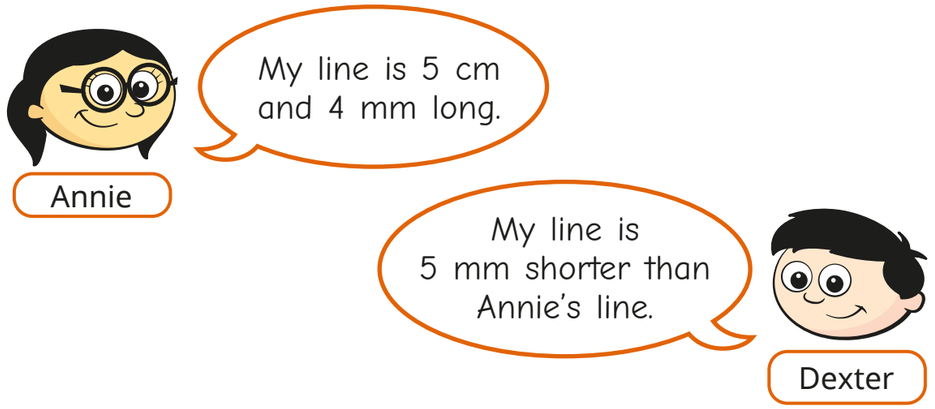

Annie and Dexter have each drawn a line.

Draw Dexter's line.

7 Draw a line that is longer than 38 mm, but shorter than 4 cm and 3 mm.

Compare answers with a partner.

© White Rose Education 2022