Fraction of an amount

White Rose MATHS

1 Annie and Mo are finding fractions of amounts.

a)

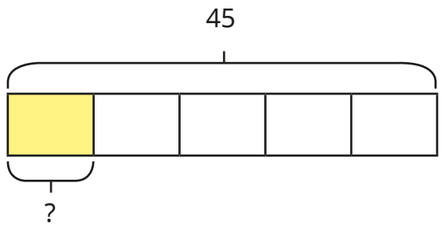

Annie is trying to find $\frac{1}{5}$ of 45

She draws this bar model.

How does the bar model represent the calculation?

What is $\frac{1}{5}$ of 45?

b) Mo is trying to find $\frac{3}{5}$ of 45

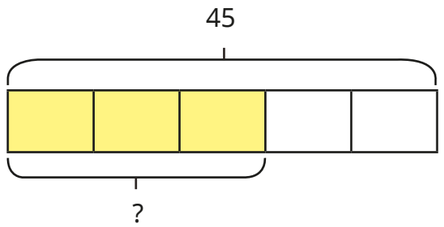

How does the bar model represent the calculation?

What is $\frac{3}{5}$ of 45?

What is the same and what is different about Annie and Mo's questions?

2 Complete the calculations.

a) $\frac{1}{3}$ of 27 = ☐ **b)** $\frac{1}{3}$ of 72 = ☐ **c)** $\frac{1}{3}$ of 90 = ☐

$\frac{2}{3}$ of 27 = ☐ $\frac{1}{6}$ of 72 = ☐ $\frac{2}{6}$ of 90 = ☐

$\frac{3}{3}$ of 27 = ☐ $\frac{1}{12}$ of 72 = ☐ $\frac{3}{9}$ of 90 = ☐

What patterns do you notice?

3 Match the calculations to the correct amounts.

$\frac{5}{8}$ of 48	32
$\frac{2}{3}$ of 48	40
$\frac{5}{6}$ of 48	30
$\frac{3}{4}$ of 48	36

© White Rose Education 2022

4 Write <, > or = to compare the calculations.

a) $\frac{5}{7}$ of 56 ◯ $\frac{5}{8}$ of 56

b) $\frac{4}{7}$ of 56 ◯ $\frac{5}{8}$ of 56

c) $\frac{2}{3}$ of 63 ◯ $\frac{5}{8}$ of 64

d) $\frac{7}{10}$ of 350 ◯ $\frac{5}{7}$ of 350

5 165 children and adults go on a school trip.

Two-thirds of the people are children.

a) How many adults are there on the school trip?

b) $\frac{3}{5}$ of the children are boys.

How many boys are there on the school trip?

c) $\frac{7}{10}$ of the children have an apple for lunch.

How many children do **not** have an apple for lunch?

6 Tick the odd one out.

$\frac{3}{4}$ of 80	$\frac{3}{8}$ of 160	$\frac{2}{3}$ of 90	$\frac{3}{4}$ of 100

Explain your choice.

7 320 people were asked to name their favourite flavour of ice cream.

Here is a pictogram showing the results.

vanilla	
strawberry	
chocolate	
mint choc chip	

a) How many people chose mint choc chip?

b) How many more people chose vanilla than chose chocolate?

© White Rose Education 2022