Y2 – Summer – Block 2 – Step 2 – Quarter past and quarter to Answers

Question	Answer
1	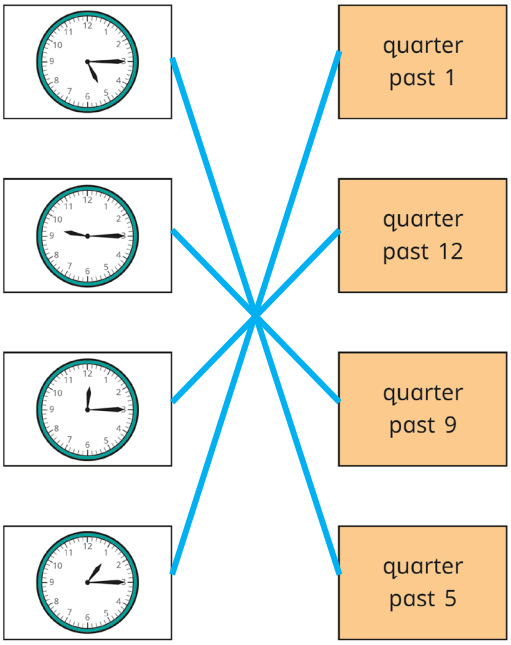 At quarter past, the minute hand points to **3**
2	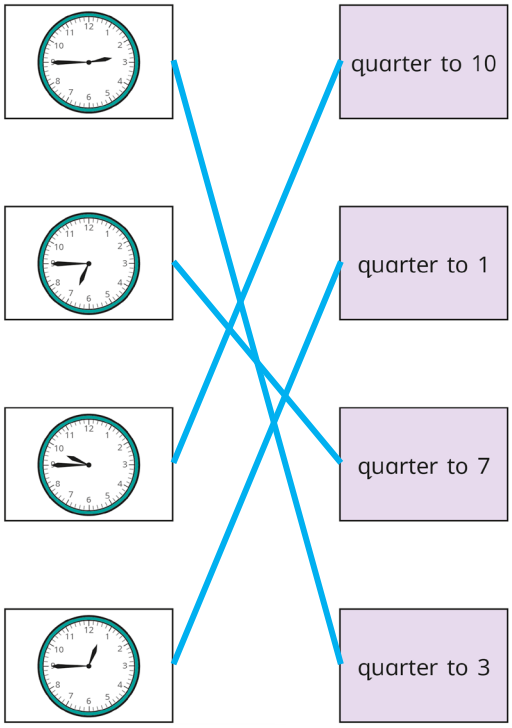 At quarter to, the minute hand points to **9**

Y2 – Summer – Block 2 – Step 2 – Quarter past and quarter to Answers (continued)

Question	Answer
3	a) quarter past 10 b) quarter to 8 c) quarter past 6 d) quarter to 11
4	a) 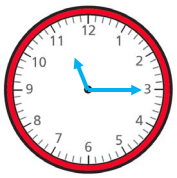 b) 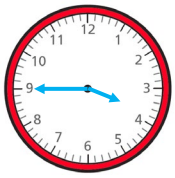 c) 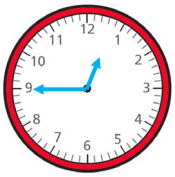 d) 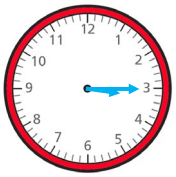
5	a) Jo knows where the numbers are on the clock even when the numbers are not shown and can see the hour hand is near 12 on both clocks. b) 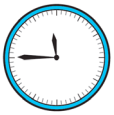 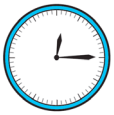 quarter to 12 quarter past 12