Quarter past and quarter to

White Rose MATHS

1 Match the clocks to the times.

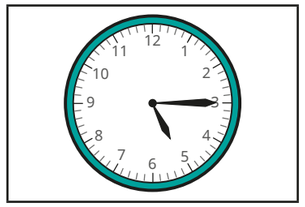

quarter past 1

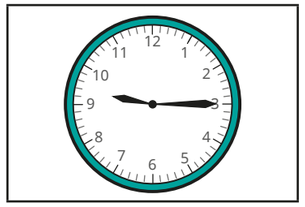

quarter past 12

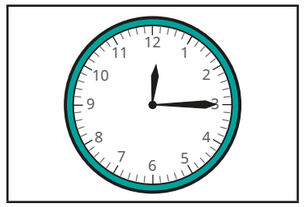

quarter past 9

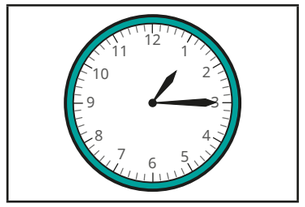

quarter past 5

Complete the sentence.

At quarter past, the minute hand points to ☐

2 Match the clocks to the times.

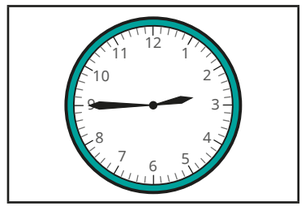

quarter to 10

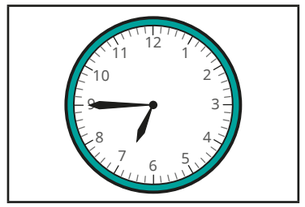

quarter to 1

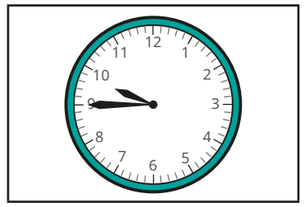

quarter to 7

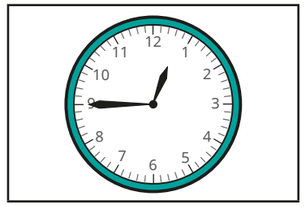

quarter to 3

Complete the sentence.

At quarter to, the minute hand points to ☐

© White Rose Education 2022

3 Write the time shown on each clock.

Use the word bank to help you.

quarter to | quarter past

a)

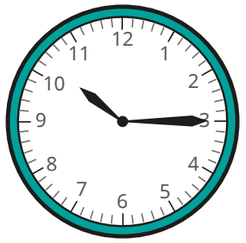

_____

b)

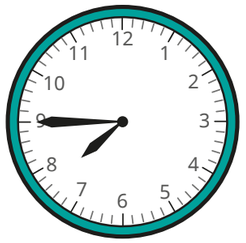

_____

c)

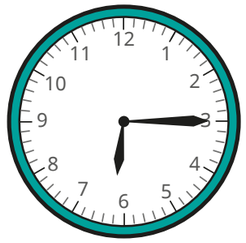

_____

d)

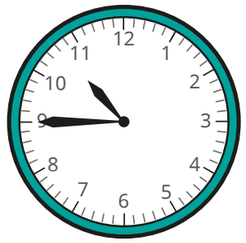

_____

4 Draw hands to show the time on each clock.

a)

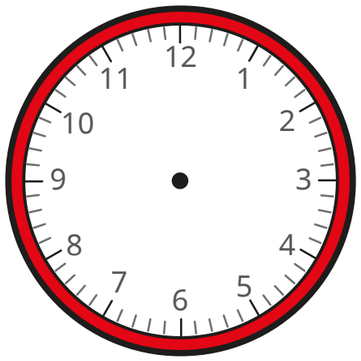

quarter past 11

b)

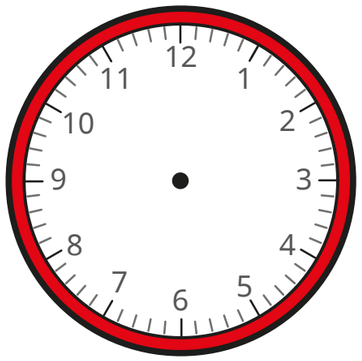

quarter to 4

c)

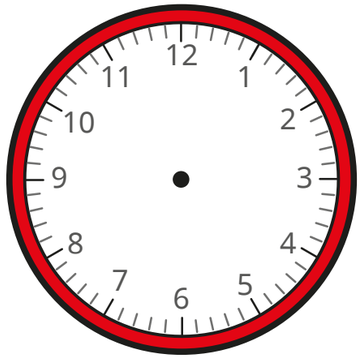

quarter to 1

d)

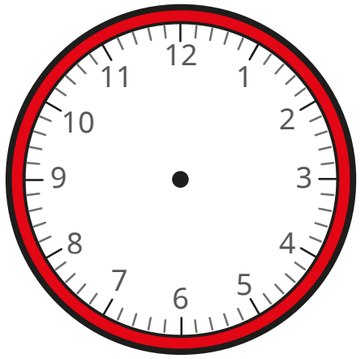

quarter past 3

5 The clocks have no numerals.

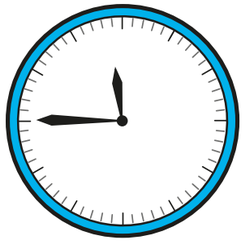

_____

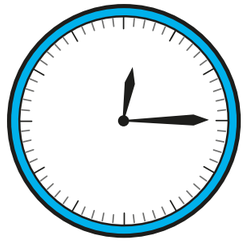

_____

a)

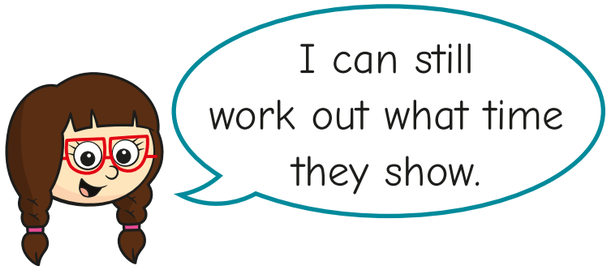

Why does Jo think this?

b) Write what time each clock shows.

© White Rose Education 2022