Describe movement

White Rose MATHS

1

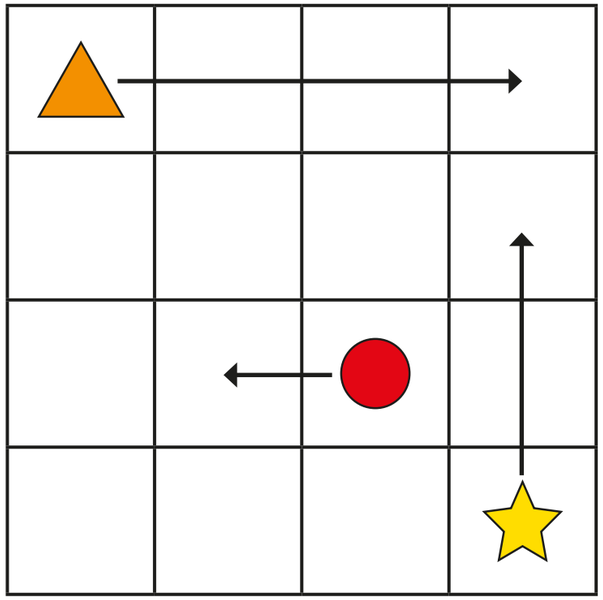

The arrows show where the shapes are moving to on the grid.

Use the words to help you complete the sentences.

up | left | right

The triangle is moving ☐ squares _____

The star is moving ☐ squares _____

The circle is moving ☐ square _____

2

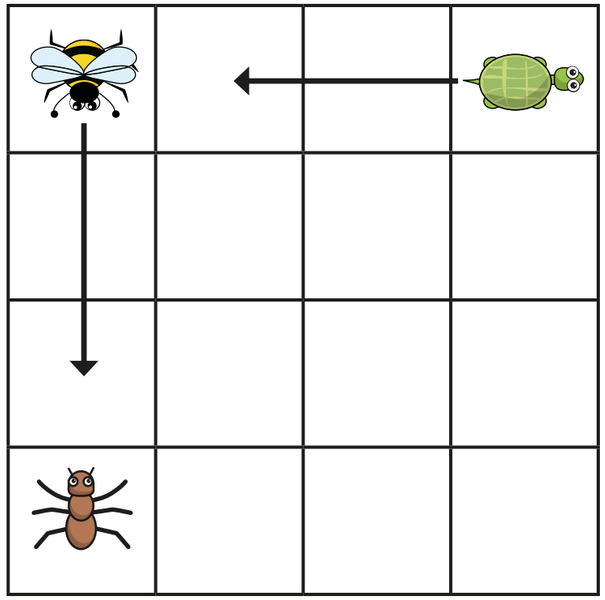

The arrows show where the animals are moving to on the grid.

a) Use the words to help you complete the sentences.

backwards | forwards

The bee is moving ☐ squares _____

Tiny is moving ☐ squares _____

b) Draw an arrow to show the ant moving 3 squares to the right.

Does it matter which way the animals are facing?

© White Rose Education 2022

3 Mo, Jo and Max are moving on a grid.

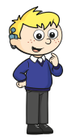 Max		cinema	school
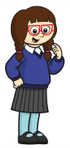 Jo			
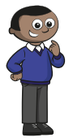 Mo		park	shop

a) Draw an arrow to show Mo moving 2 squares forwards.

Where does Mo end up? _____

b) Draw arrows to show Jo moving 3 squares forwards and 2 squares left.

Where does she end up? _____

c) Max needs to get to the shop.

How could he get there?

4

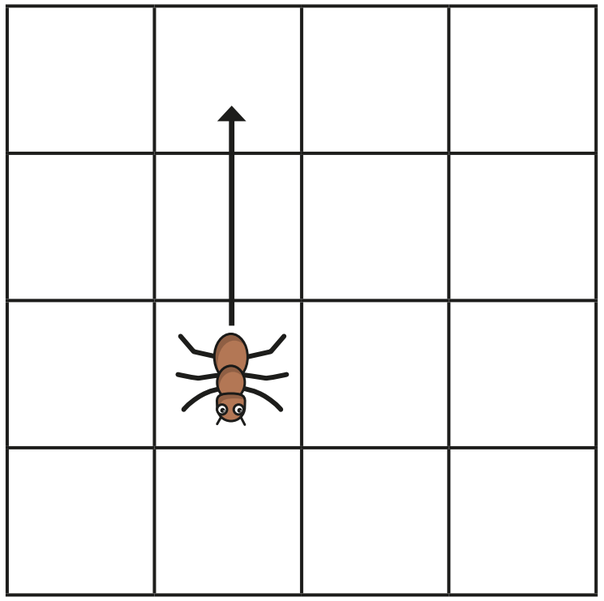

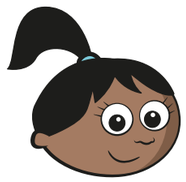

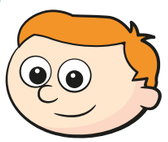

Sam and Ron are describing movement.

Sam

The ant is moving 2 squares up.

The ant is moving 2 squares backwards.

Ron

Who do you agree with? _____

Talk about it with a partner.

© White Rose Education 2022