Describe turns

White Rose MATHS

1 Match the pictures to the turns.

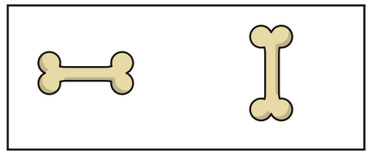

full turn

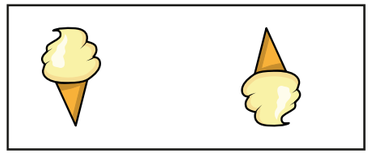

half turn

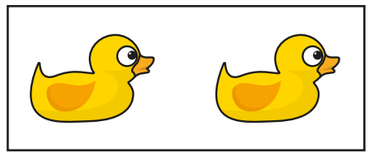

quarter turn

2

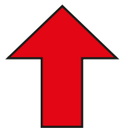

First the arrow is pointing up.

Then it turns half a turn.

a) Draw to show what the arrow looks like now.

b) Complete the sentence.

Now the arrow is pointing _____

3 Match the pictures to the turns.

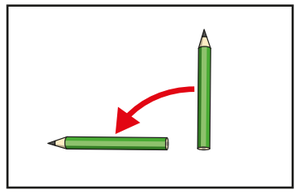

quarter turn clockwise

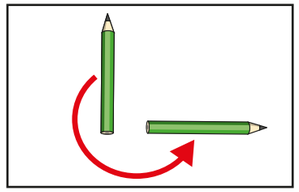

quarter turn anticlockwise

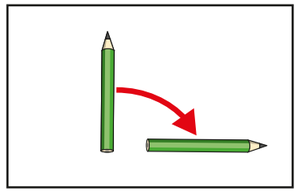

three-quarter turn clockwise

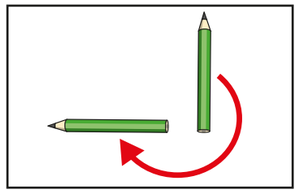

three-quarter turn anticlockwise

4 Draw to show what the triangle will look like after each turn.

a)

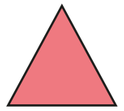

a quarter turn clockwise

b)

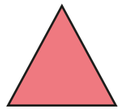

a three-quarter turn anticlockwise

What do you notice?

© White Rose Education 2022

5 Choose words to complete the sentences.

quarter | half | three-quarter

clockwise | anticlockwise

a)

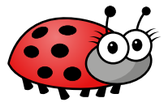

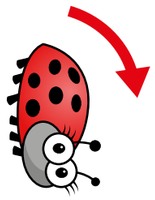

before **after**

The ladybird has turned a _____

turn _____

b)

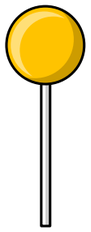

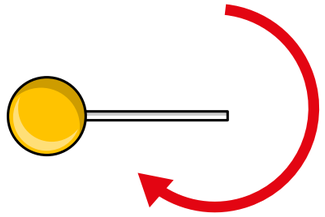

before **after**

The lollipop has turned a _____

turn _____

c)

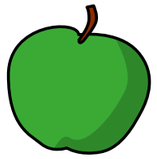

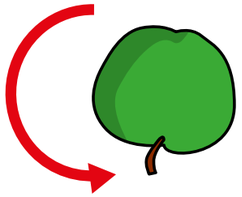

before **after**

The apple has turned a _____

turn _____

6

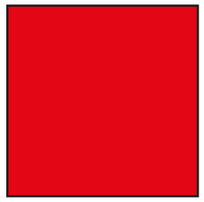

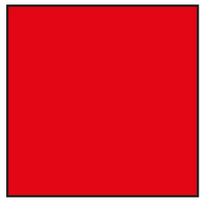

A square has been turned.

before **after**

Complete the sentence.

The square has turned a _____

turn _____

Is there more than one answer?

© White Rose Education 2022